
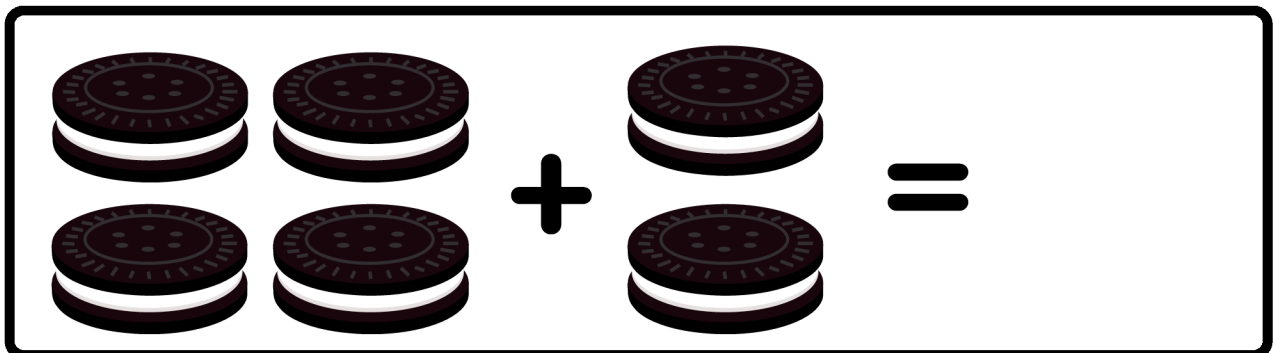








OREO Addition

Write the sum of the oreos on each box after the equal sign.




OREO Subtraction

Write the difference of the oreos on each box after the equal sign.




OREO Counting


Count then write the number of the oreos on each box.




Three Oreo cookies are arranged horizontally. To the right of the cookies is a square box for writing the count.



Seven Oreo cookies are arranged in two rows: three in the top row and four in the bottom row. To the right of the cookies is a square box for writing the count.




Eight Oreo cookies are arranged in two rows of four. To the right of the cookies is a square box for writing the count.



Five Oreo cookies are arranged in two rows: three in the top row and two in the bottom row. To the right of the cookies is a square box for writing the count.



OREO milk dunk TRACE

Dunk the oreo to the milk by tracing the lines.



Which has OREO?

Encircle the food that has oreo then draw a line from it going to the oreo.



COOKIE match

Match the cookie with the Jar it belongs.

